Complete set for Architecture and Landscape - 2013

W U S PHOTO COPY SERVICE UNIVERSITY OF MORATUWA

PHOTO W U S UNIVERSITY OF MORATUWA

2530

**DEPARTMENT OF ARCHITECTURE**
**FACULTY OF ARCHITECTURE - UNIVERSITY OF MORATUWA**

**Aptitude Test for the Admission to the Bachelor of Architecture (B Arch) Degree & Bachelor of Landscape Architecture (B L A) Degree - 2013**

(Three Hours) - 03 hrs

Instruction to candidates

1. Answer all THREE questions
2. All questions to be answered in ENGLISH only
3. All questions to be answered on the question paper itself
4. Write your index number in all answer sheets
5. Question No 3 will be given **one hour** before the closing time.
6. **STOP** when instructed and place paper face down on your desks

**QUESTION ONE (40 MARKS)**

Given are drawings of four objects in Two Dimensions.

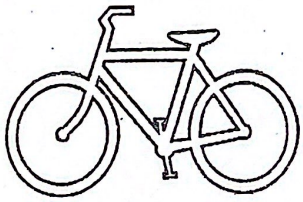

.....

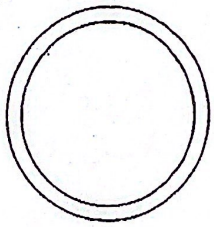

.....

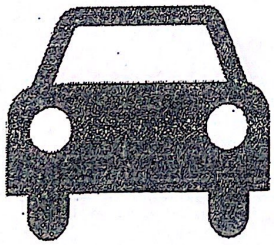

.....

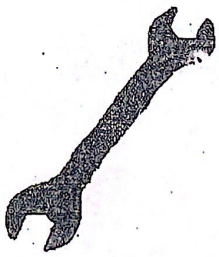

.....

1.1 Identify all four objects. **(4 MARKS)**

INDEX NO:.....



APTITUDE TEST GUIDER
The leading aptitude test guiding programme (University of Moratuwa aptitude tests)

PHOTO COPY SERVICE
UNIVERSITY OF MORATUWA



1.2. Re-draw each of the four objects in Three Dimensions (3D) **(16 MARKS)**

APTITUDE TEST GUIDER
The leading aptitude test guiding programme (University of Moratuwa aptitude tests)

1.3 Select **three** from the previous four objects and make an expressive composition.

**(20 MARKS)**

APTITUDE TEST GUIDER
The leading aptitude test guiding programme (University of Moratuwa aptitude tests)

WUS
PHOTO COPY SERVICE
UNIVERSITY OF MORATUWA

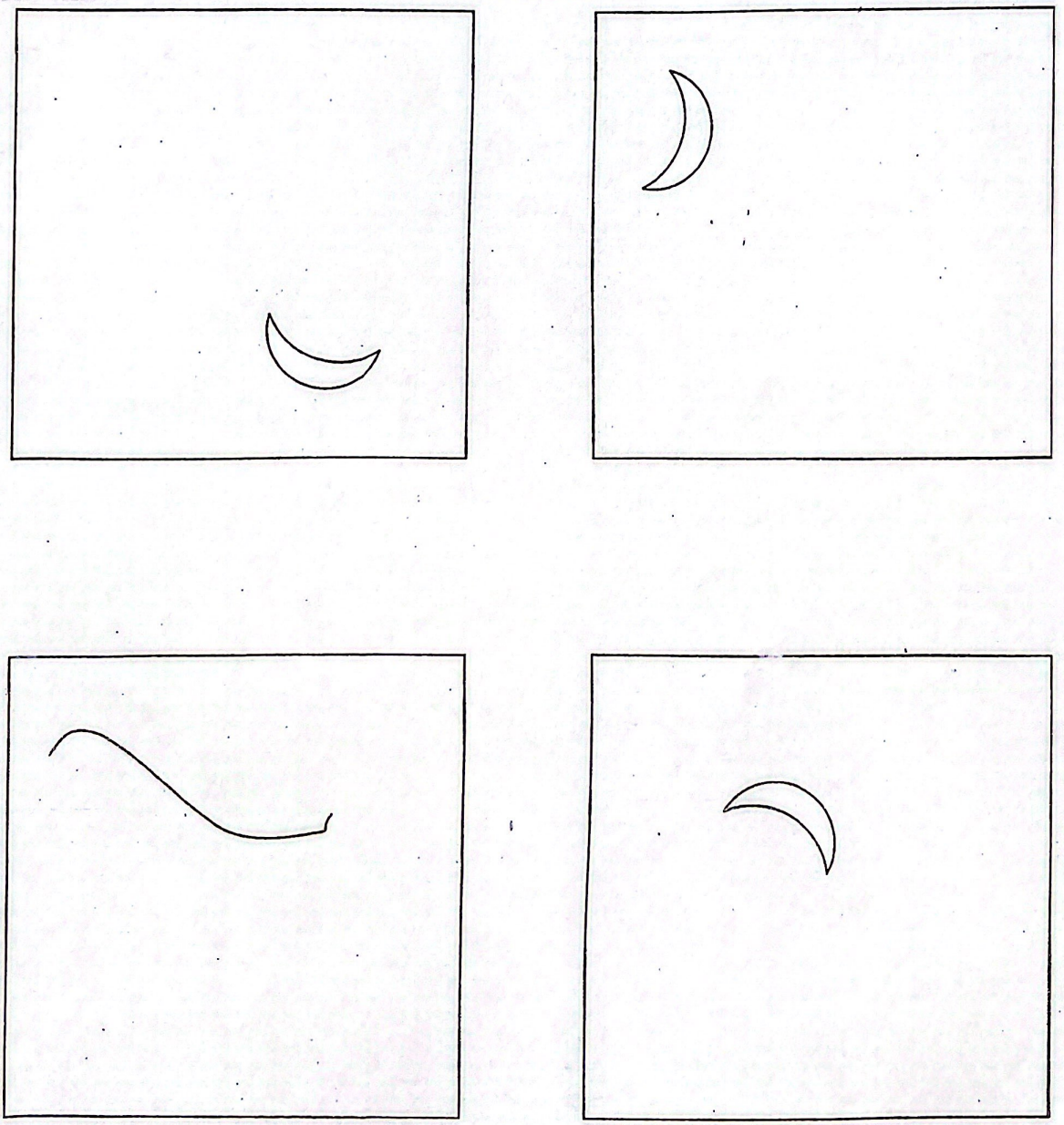

**QUESTION TWO (30 MARKS)**

In each of the following use your **imagination** to create an **original sketch or drawing incorporating the lines** already **provided**. Create a story with the four **sketches / drawings.**

**Give a title.**

The drawings you create can for example; express movement or action, incorporate humour / emotion / fantasy, be unusual in their visualisation etc.....

APTITUDE TEST GUIDER
The leading aptitude test guiding programme (University of Moratuwa aptitude tests)

**QUESTION THREE – 60 MINUTES** (30 MARKS)

- All questions need to be answered by **circling** the appropriate answer on the question paper itself
- **STOP** when instructed and place paper face down on your desks

**3.1**

Identify the shape that is identical to the one on the **left.**
There maybe more than one which is exactly the same. Circle the correct answer/s.

| | | |
|---|---|---|
| 01 | 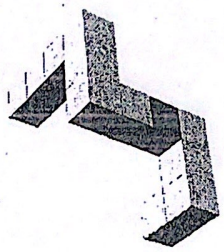 | 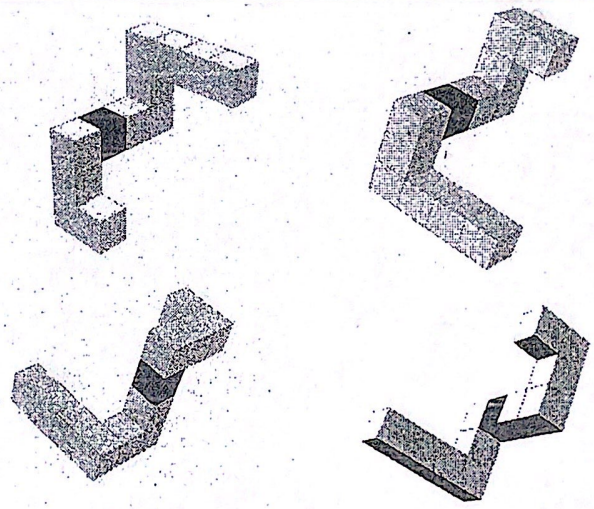 |
| 02 | 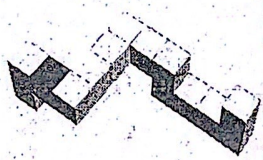 | 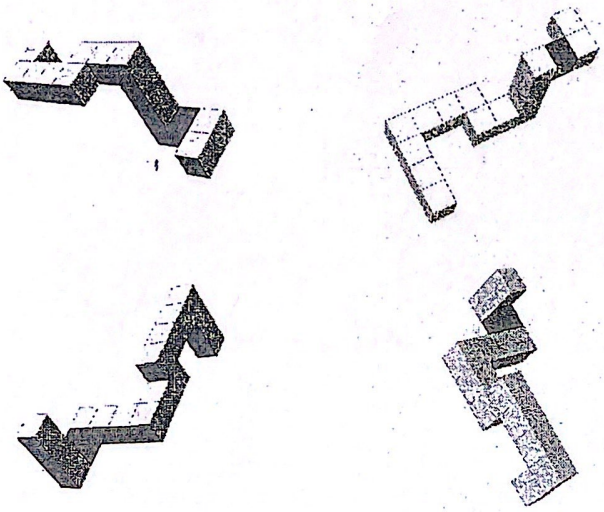 |

APTITUDE TEST GUIDER
The leading aptitude test guiding programme (University of Moratuwa aptitude tests)

INDEX NO:

PHOTO COPY SERVICE
UNIVERSITY OF MORATUWA

| | | |
|---|---|---|
| 03 | 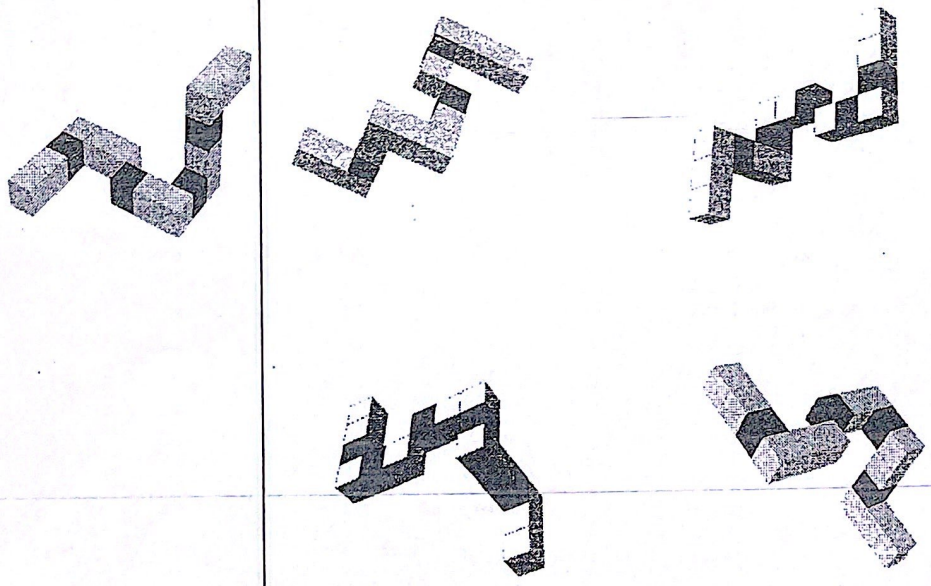 | |
| 04 | 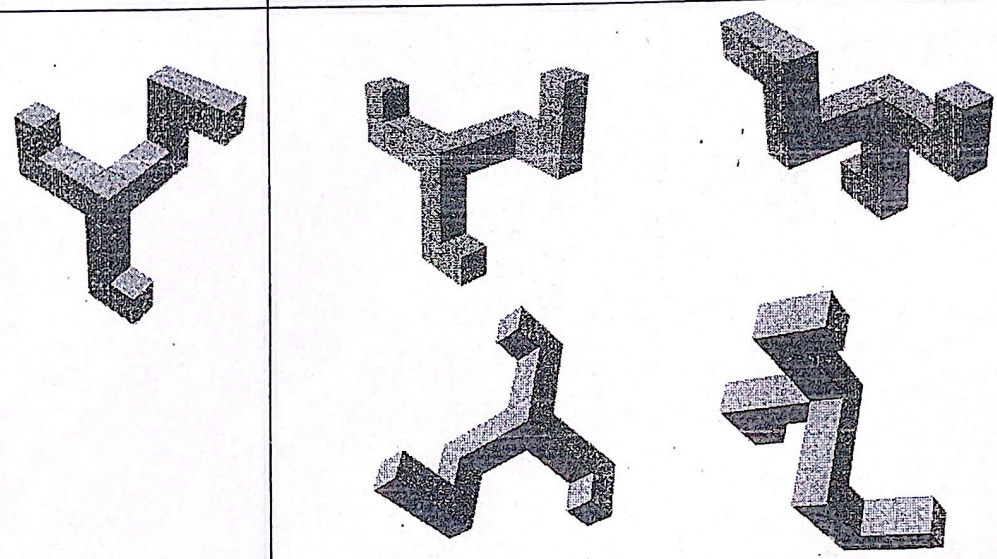 | |
| 05 | 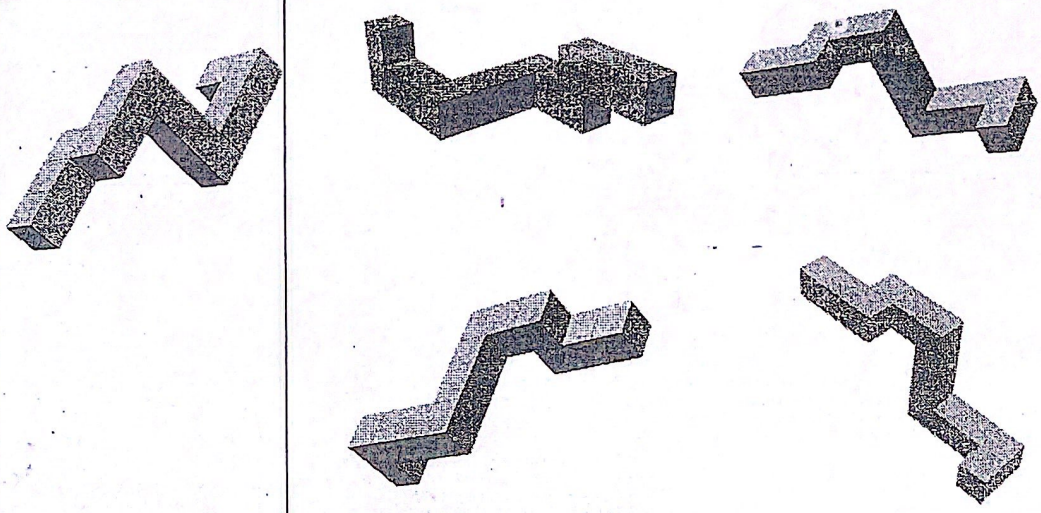 | |

APTITUDE TEST GUIDER
The leading aptitude test guiding programme (University of Moratuwa aptitude tests)

| | | |
|---|---|---|
| 06 | 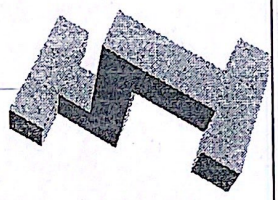 | 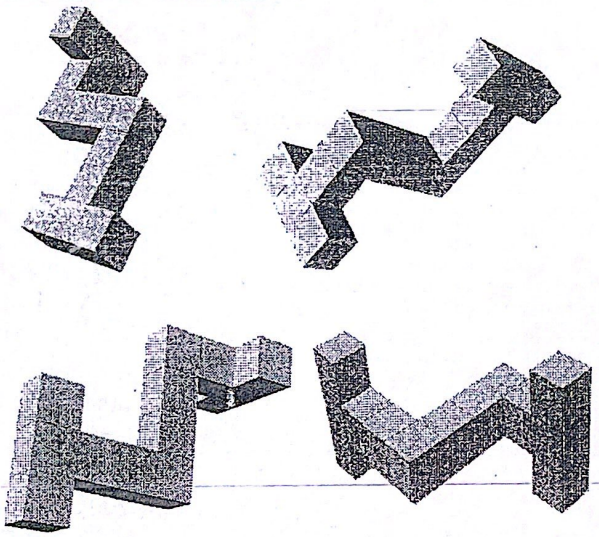 |
| 07 | 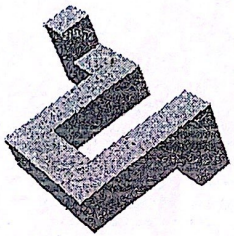 | 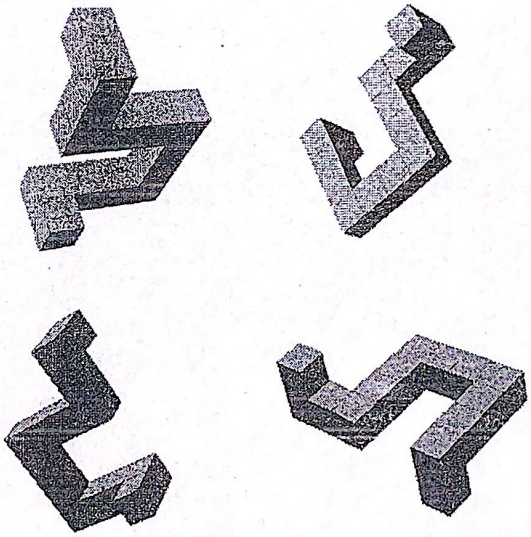 |
| 08 | 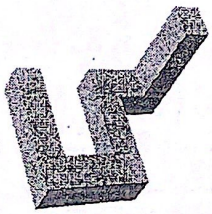 | 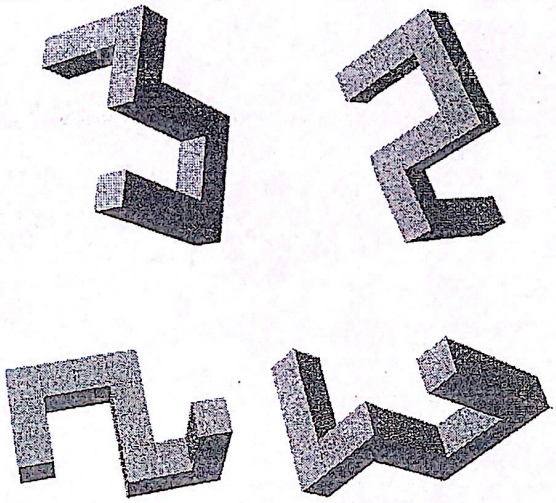 |

APTITUDE TEST GUIDER
The leading aptitude test guiding programme (University of Moratuwa aptitude tests)

WUS
PHOTO COPY SERVICE
UNIVERSITY OF MORATUWA.

INDEX NO:

| | | |
|---|---|---|
| 09 | 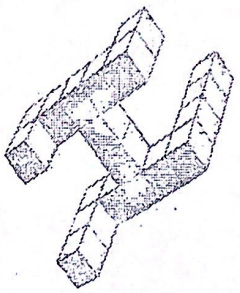 | 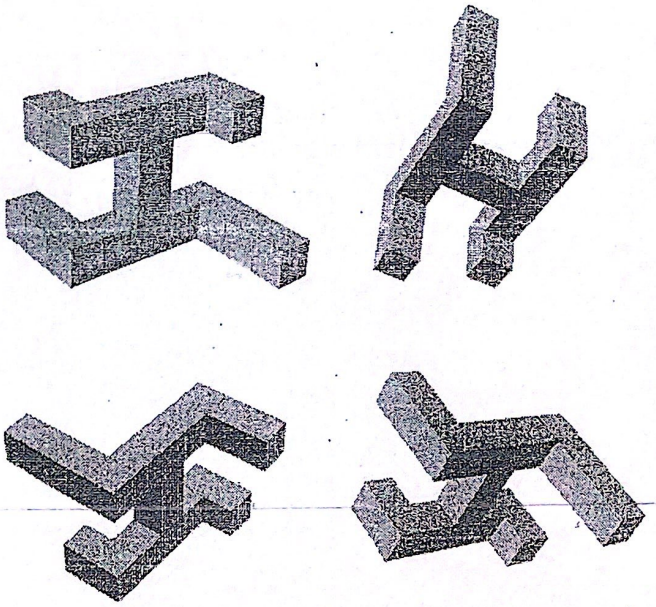 |
| 10 | 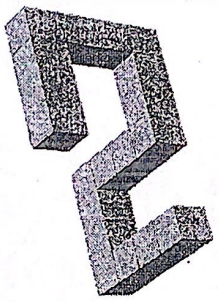 | 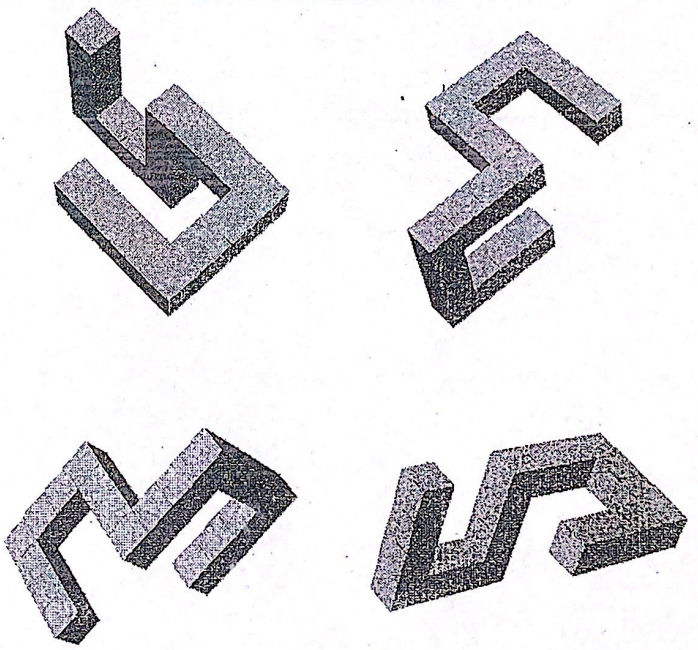 |

APTITUDE TEST GUIDER
The leading aptitude test guiding programme (University of Moratuwa aptitude tests)

**3.2** The templates given fold into a particular form. Select the correct form & Underline.

| | | |
|---|---|---|
| 11 | 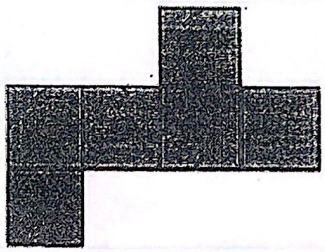 | 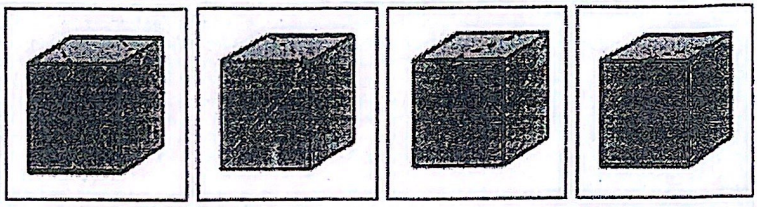 |
| 12 | 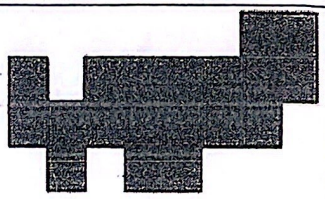 | 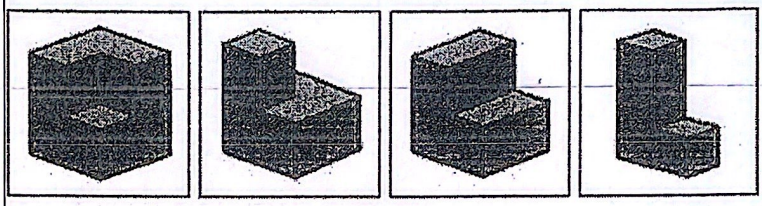 |
| 13 | 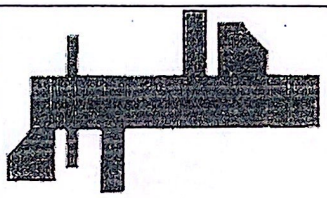 | 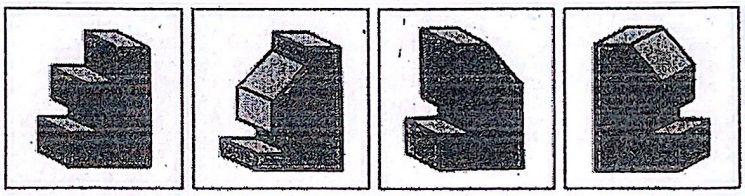 |
| 14 | 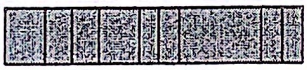 | 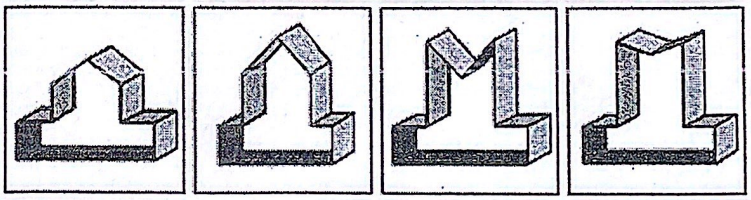 |
| 15 | 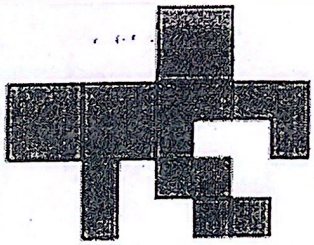 | 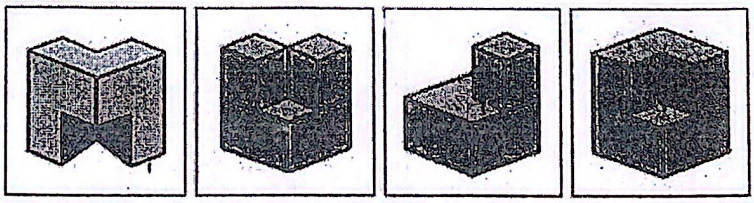 |
| 16 | 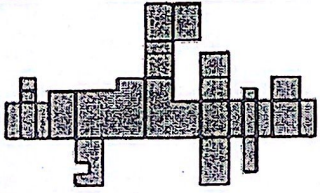 | 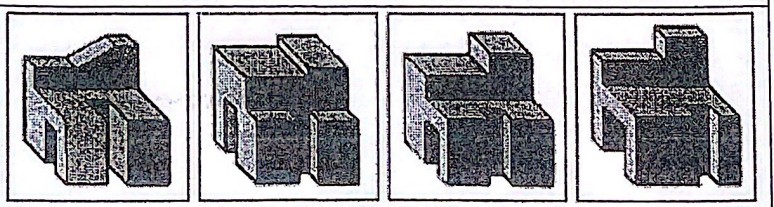 |

APTITUDE TEST GUIDER
The leading aptitude test guiding programme (University of Moratuwa aptitude tests)

WUS
PHOTO COPY SERVICE
UNIVERSITY OF MORATUWA

INDEX NO:

| | | |
|---|---|---|
| 17 | 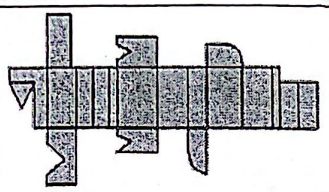 | 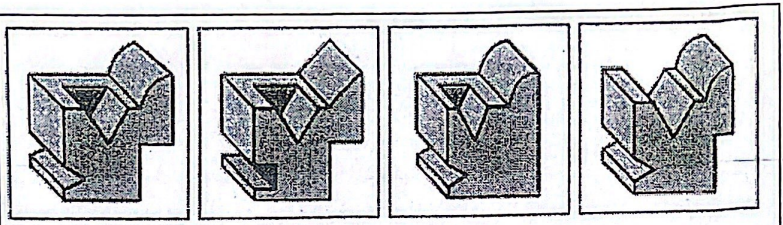 |
| 18 | 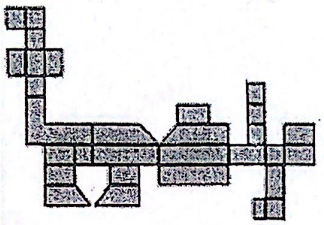 | 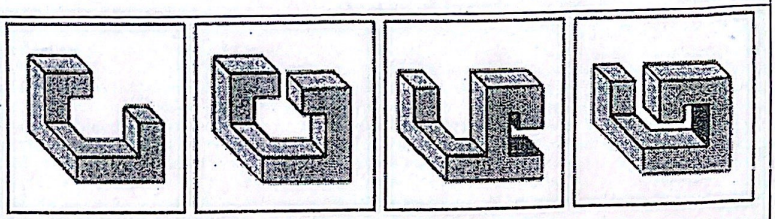 |
| 19 | 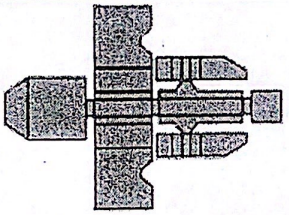 | 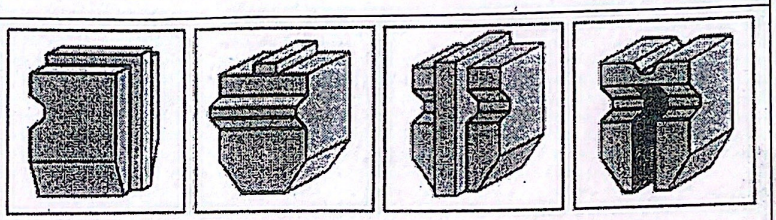 |
| 20 | 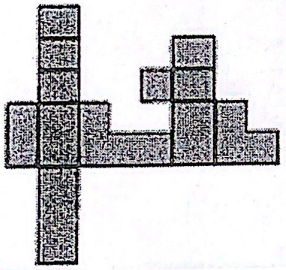 | 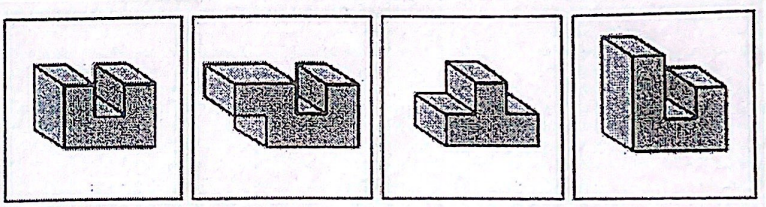 |

**3.3** Select the correct answer & Circle.

| | | | |
|---|---|---|---|
| 21 | 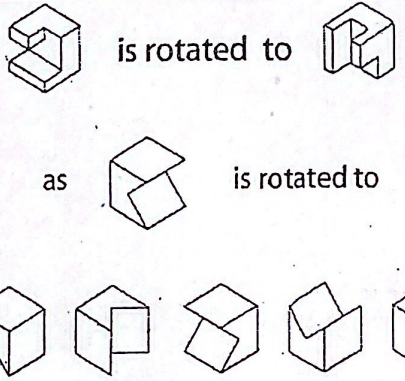 | 22 | 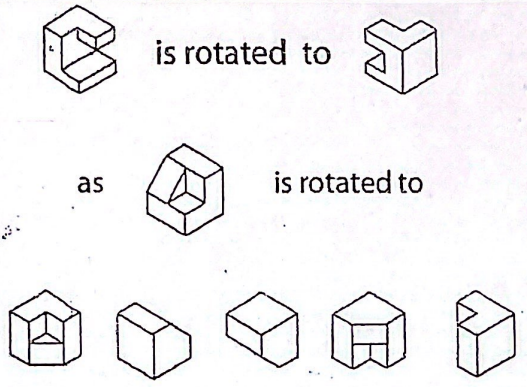 |

APTITUDE TEST GUIDER
The leading aptitude test guiding programme (University of Moratuwa aptitude tests)

| | | | |
|---|---|---|---|
| 23 | 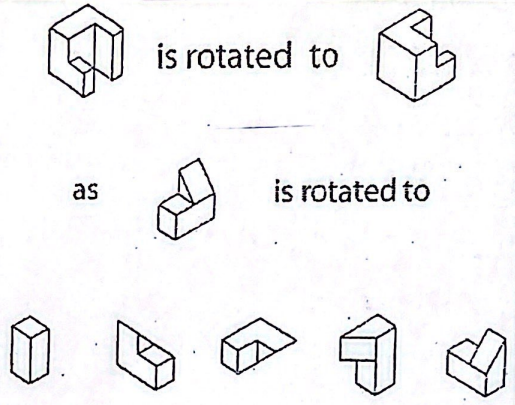  | 24 | 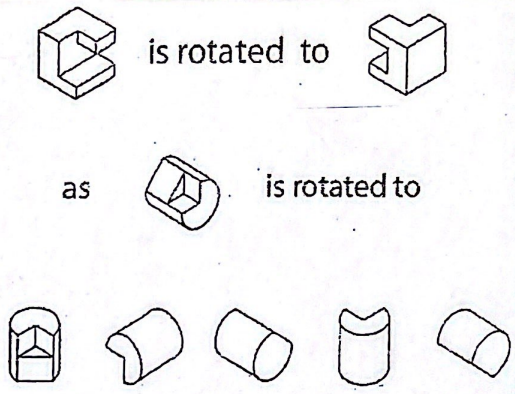  |
| 25 | 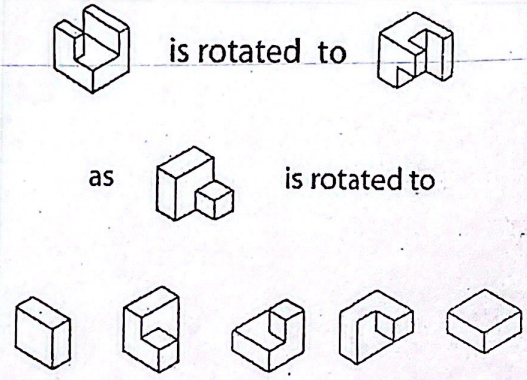  | 26 | 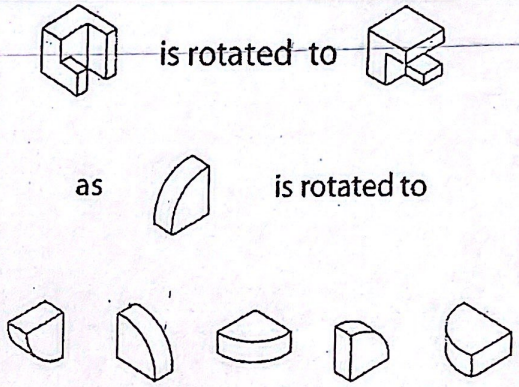  |

**3.4** Select the correct answer & Circle. There maybe more than one which is exactly the same.

| | |
|---|---|
| 27 | 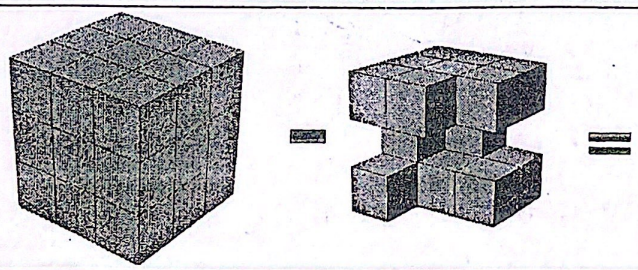 |
| | 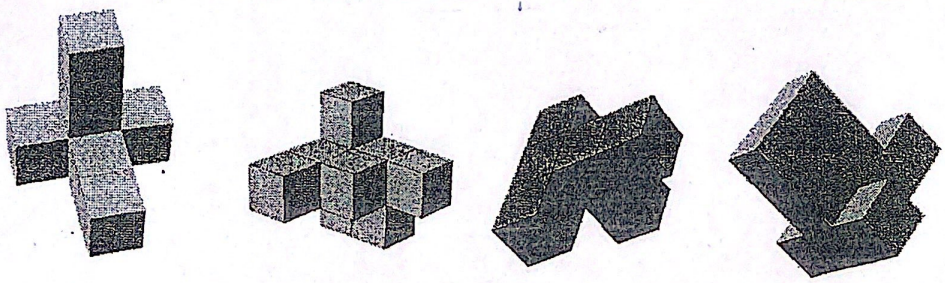 |

INDEX NO:

PHOTO COPY SERVICE
UNIVERSITY OF MORATUWA



28

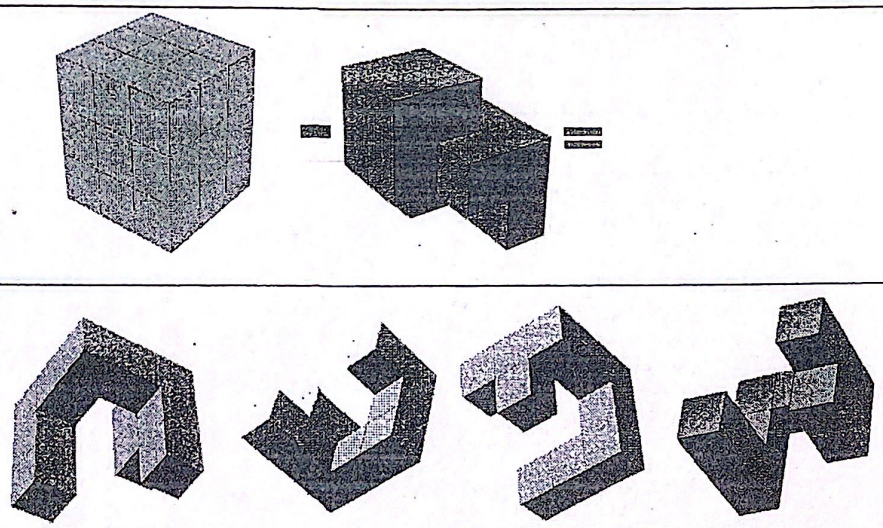

29

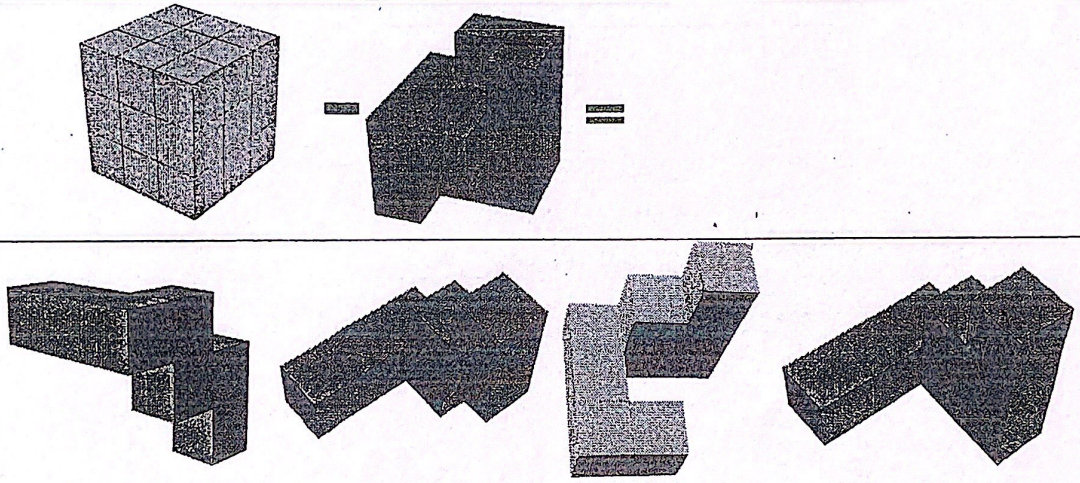

30

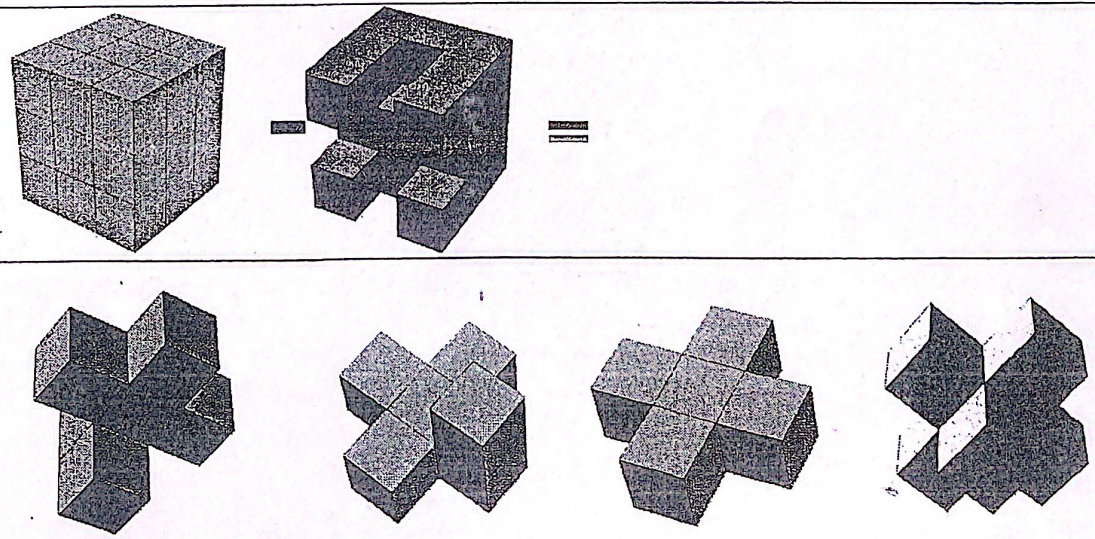

STOP

APTITUDE TEST GUIDER
The leading aptitude test guiding programme (University of Moratuwa aptitude tests)