W U S
PHOTO COPY SERVICE
UNIVERSITY OF MORATUWA

DEPARTMENT OF ARCHITECTURE
FACULTY OF ARCHITECTURE - UNIVERSITY OF MORATUWA

Aptitude Test for the Admission to the Bachelor of Architecture (B Arch) Degree & Bachelor of Landscape Architecture (B L A) Degree - 2014

(Three Hours) - 03 hrs

Instructions to candidates

1. Answer all **THREE** questions.
2. All questions to be answered in ENGLISH only.
3. All questions to be answered on the question paper itself.
4. Write your index number in all answer sheets.
5. Question No. 3 will be given **one hour** before the closing time.
6. **STOP** when instructed and place paper face down on your desks.

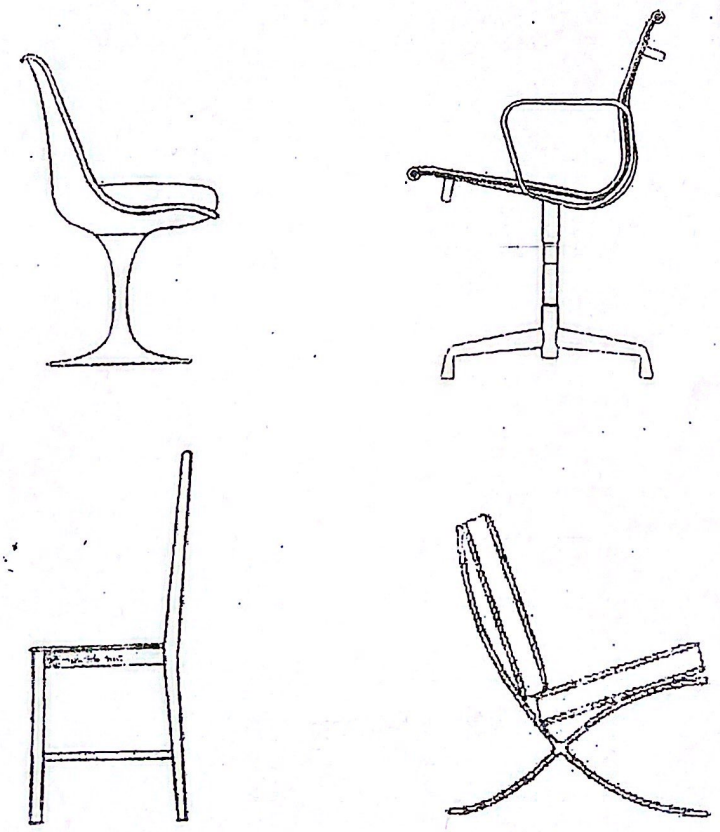

QUESTION ONE (20 MARKS)

Given are drawings of four chairs in Two Dimensions.

Re-draw each of the four chairs in Three Dimensions (**3D**) in the spaces given in page 2.

Propose a colour scheme for these chairs and colour your drawings accordingly.

INDEX NO: .....

APTITUDE TEST GUIDER
The leading aptitude test guiding programme (University of Moratuwa aptitude tests)

WUS PHOTO COPY SERVICE UNIVERSITY OF MORATUWA

QUESTION TWO (50 MARKS)

You are the leader of a group of 12 undergraduate students, on a training exercise, during your leadership training programme. Your group has been assigned to a task of crossing, a 3m deep river in two different locations.

None of your group members are allowed to swim across and **you are asked to propose design solutions** for each of these locations, which enable the group to cross the river safely.

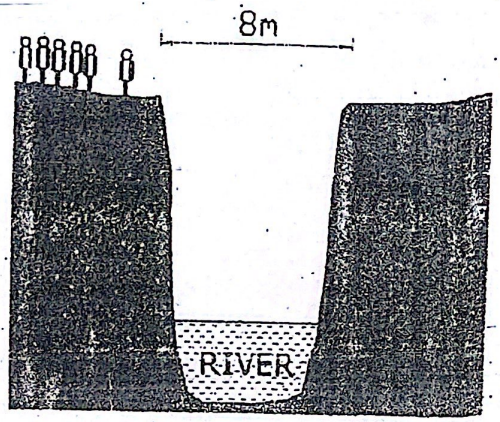

Location 1:

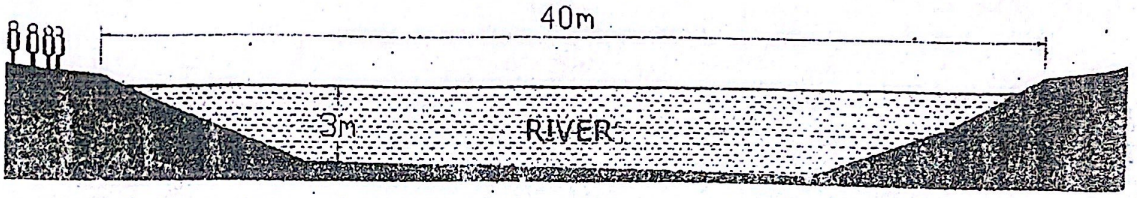

Location 2:

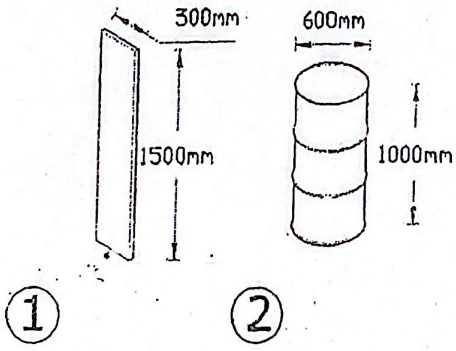

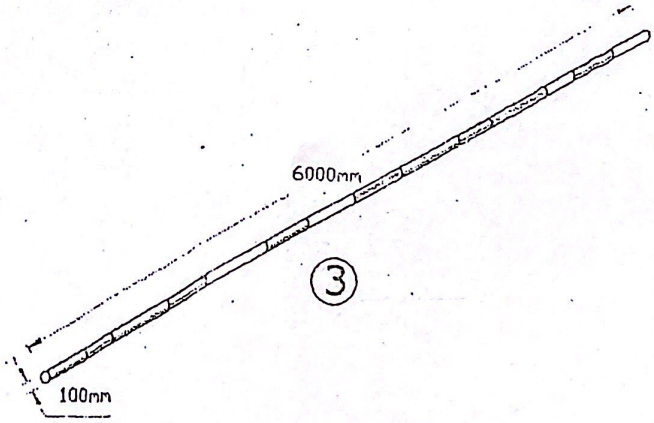

When formulating the solution, you can to use **only** the following resources, available for you at each location.

1. 6 units of 1500mm x 300mm size Timber planks
2. 6 units of 1000mm high x 600mm diameter, sealed metal Barrels.
3. 20 units of 6000mm long x 100mm diameter Bamboo Poles.
4. 10 units of 5000mm long Ropes.

2.1 Explain both of your design solutions with three dimensional sketches in space provided on page **4**. **(30 MARKS)**

2.2 Select one of those situations and draw a scene of your group crossing the river in space provided on page **5**. You are expected to colour your drawing. **(20 MARKS)**

APTITUDE TEST GUIDER
The leading aptitude test guiding programme (University of Moratuwa aptitude tests)

PHOTO COPY SERVICES
UNIVERSITY OF MORATUWA

QUESTION THREE – 60 MINUTES (30 MARKS)

- All questions need to be answered by **circling** the appropriate answer on the question paper itself
- **STOP** when instructed and place paper face down on your desks

3.1

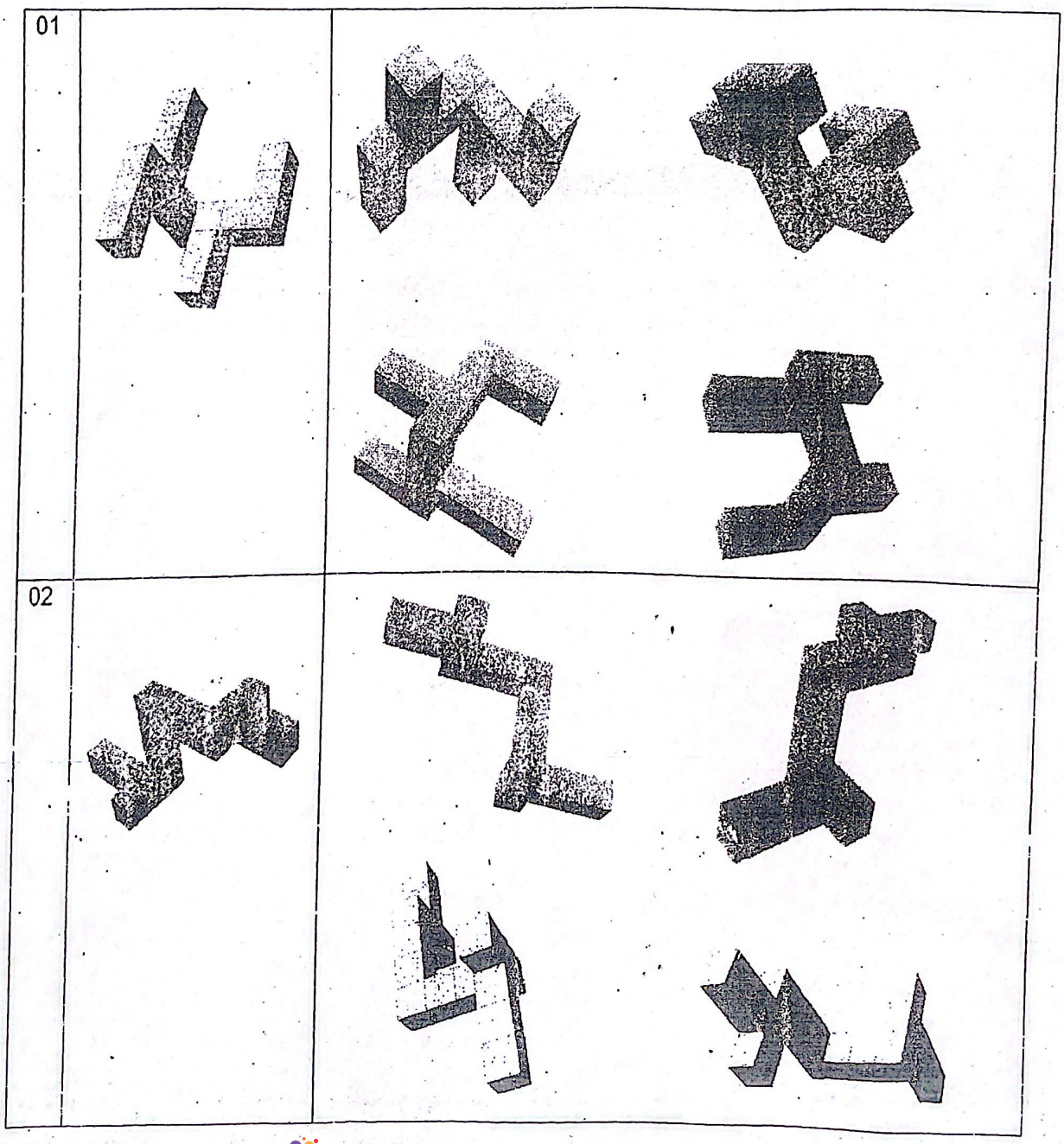

Identify the shape that is identical to the one on the **left.**
There maybe more than one which is exactly the same. Circle the correct answer/s.

APTITUDE TEST GUIDER
The leading aptitude test guiding programme (University of Moratuwa aptitude tests)

WUS
PHOTO COPY SERVICE
UNIVERSITY OF MORATUWA

03	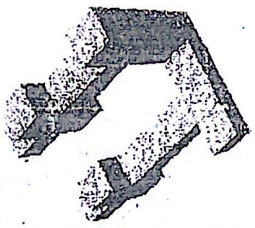	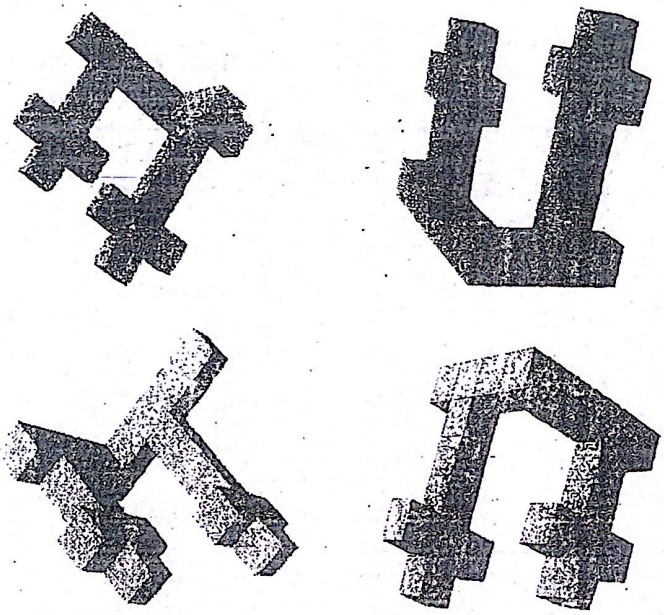
04	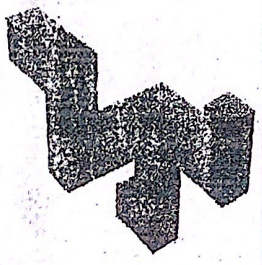	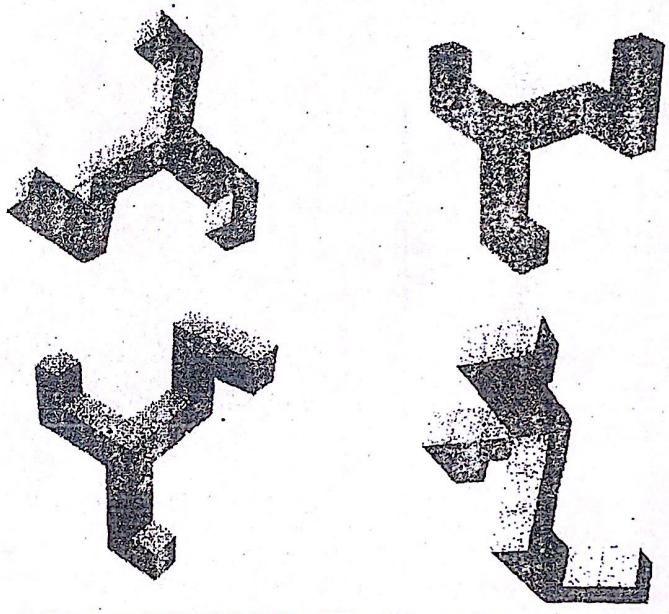
05	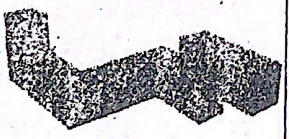	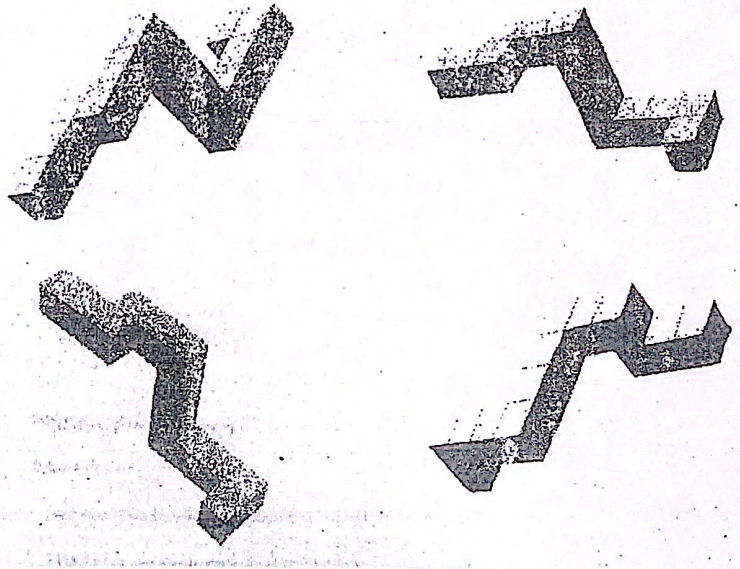

APTITUDE TEST GUIDER
The leading aptitude test guiding programme (University of Moratuwa aptitude tests)

PHOTO COPY SERVICE
W U S
UNIVERSITY OF MORATUWA

INDEX NO:

06

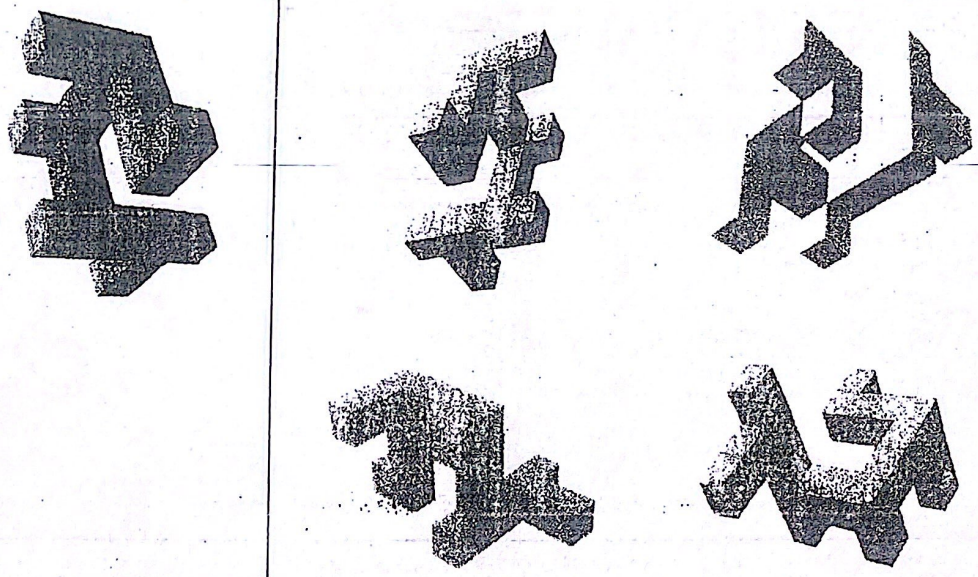

07

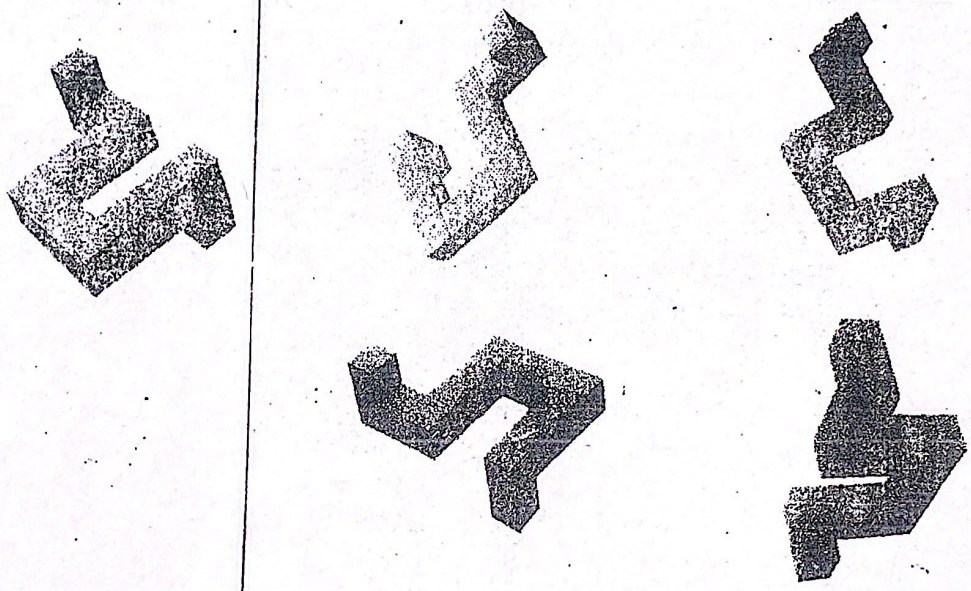

08

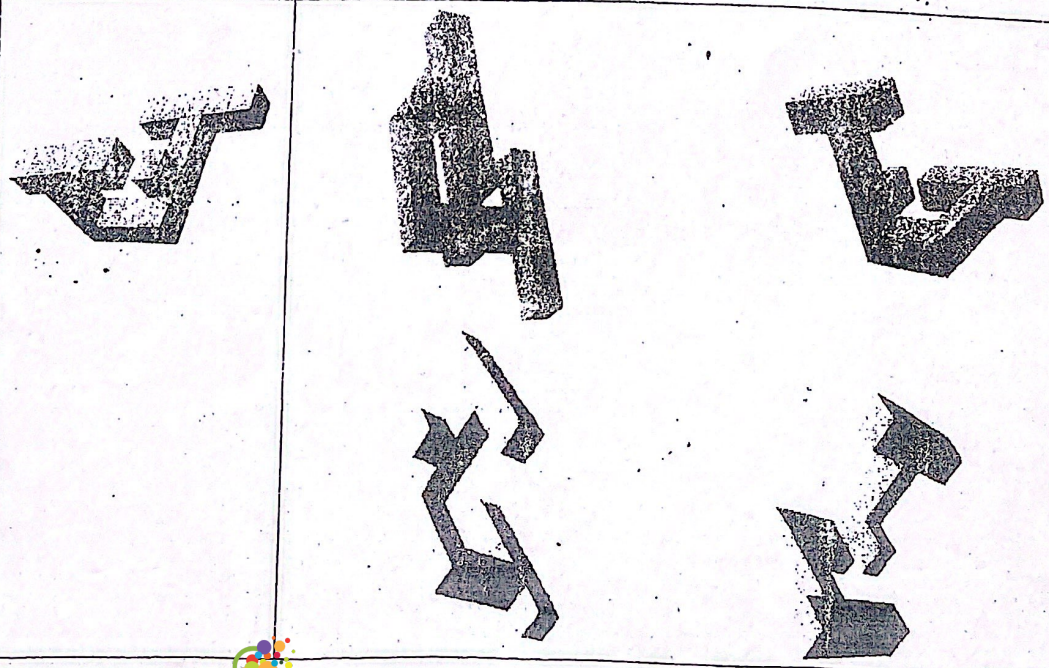

APTITUDE TEST GUIDER
The leading aptitude test guiding programme (University of Moratuwa aptitude tests)

WUS
PHOTO COPY SERVICE
UNIVERSITY OF MORATUWA

09	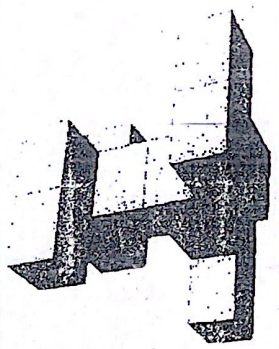	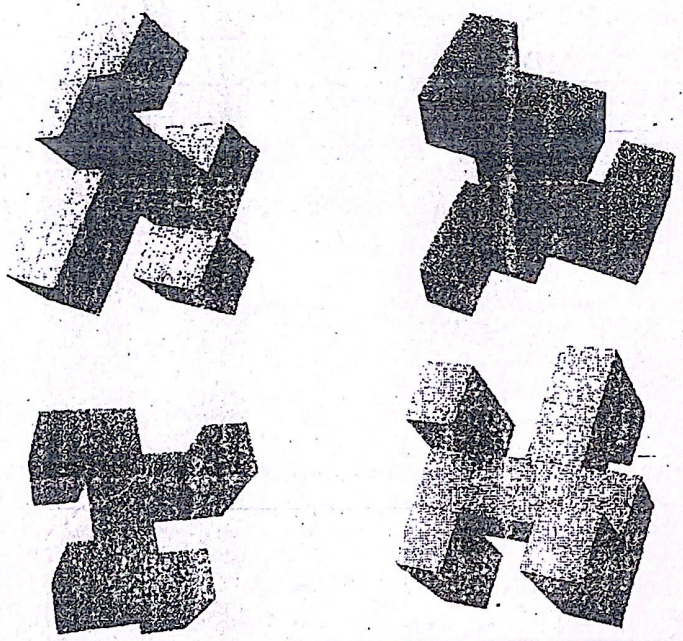
10	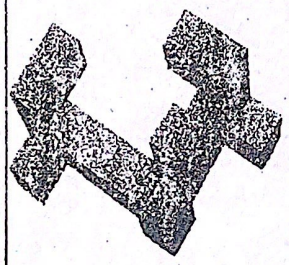	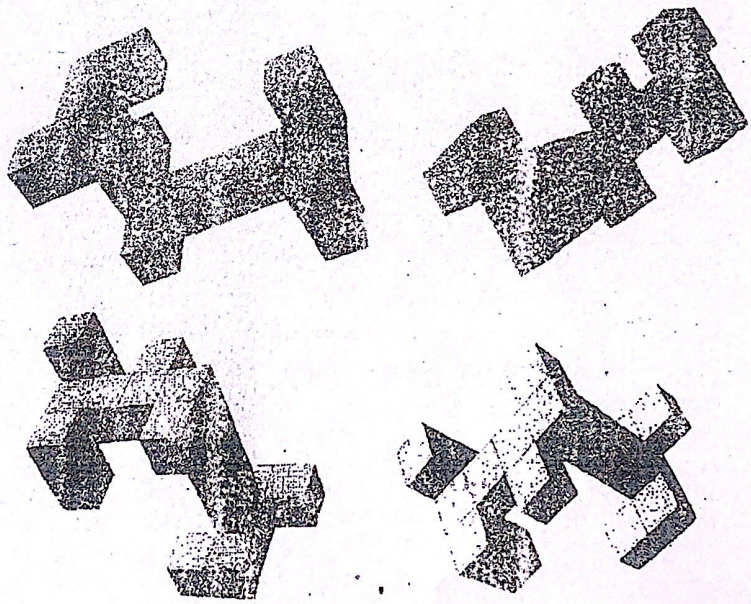

3.2 Select the correct answer & Circle: There maybe more than one which is exactly the same.

11.

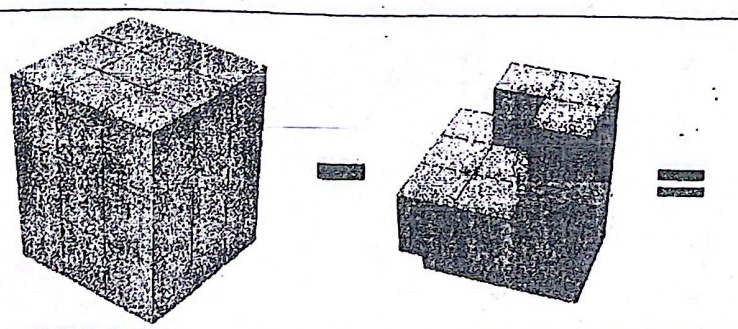

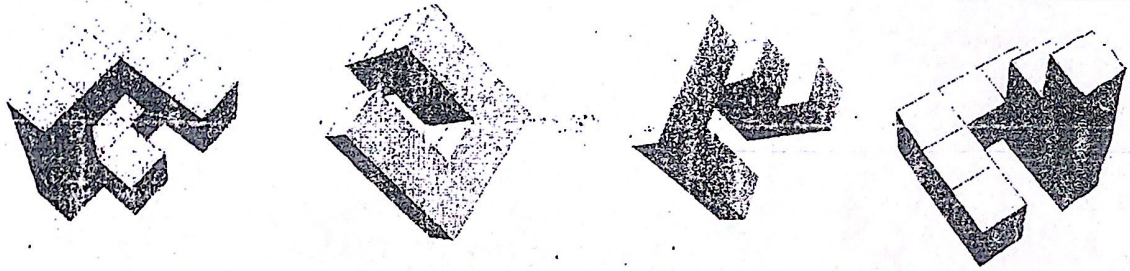

12

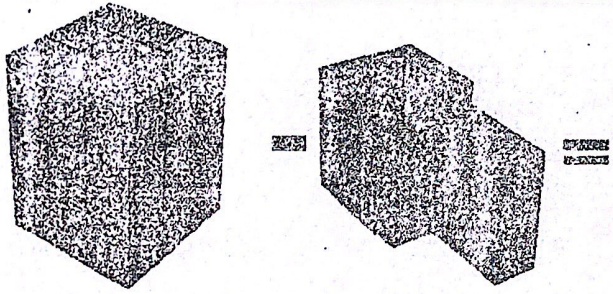

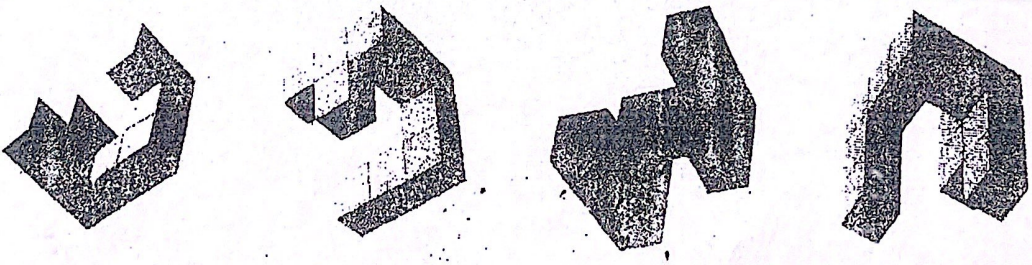

13

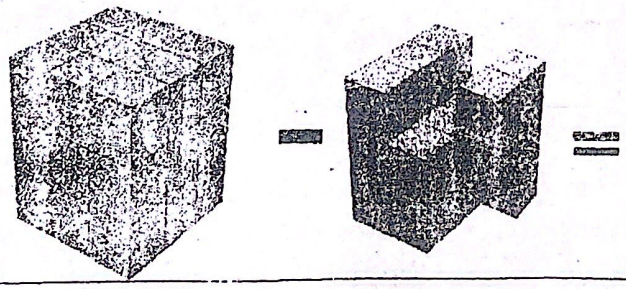

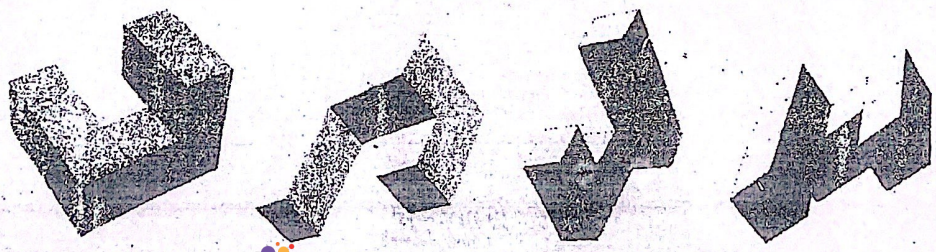

APTITUDE TEST GUIDER
The leading aptitude test guiding programme (University of Moratuwa aptitude tests)

WUS
PHOTO COPY SERVICE
UNIVERSITY OF MORATUWA

14

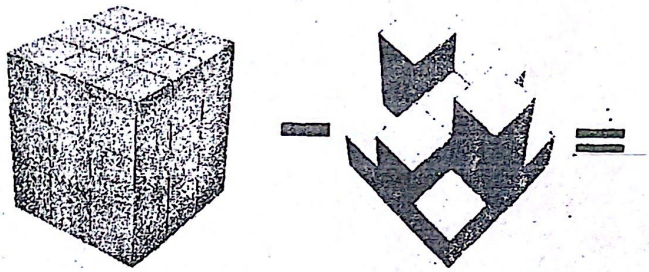

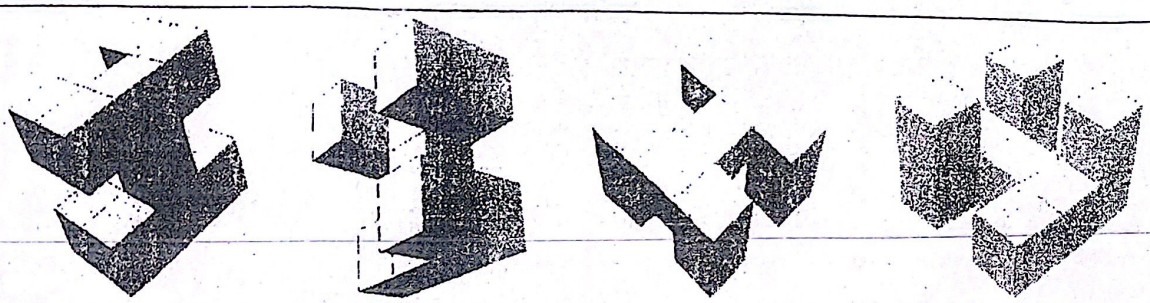

15

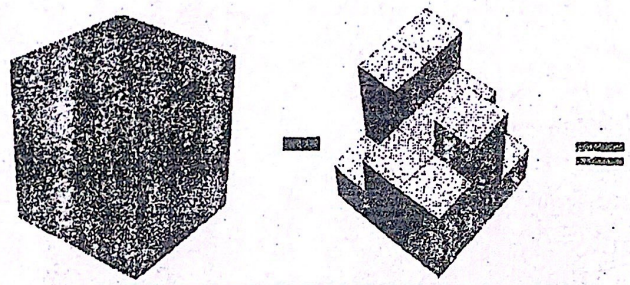

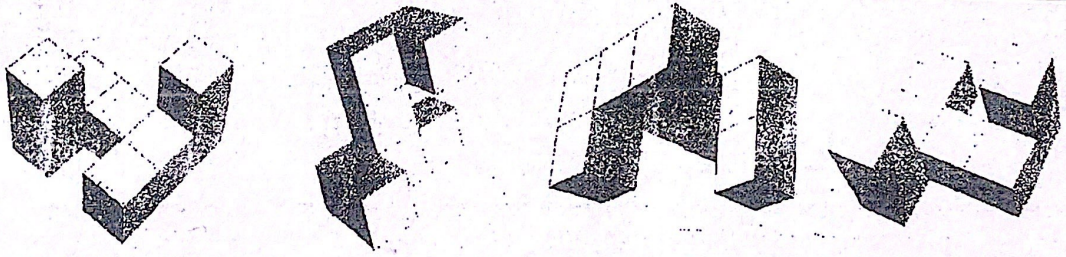

16

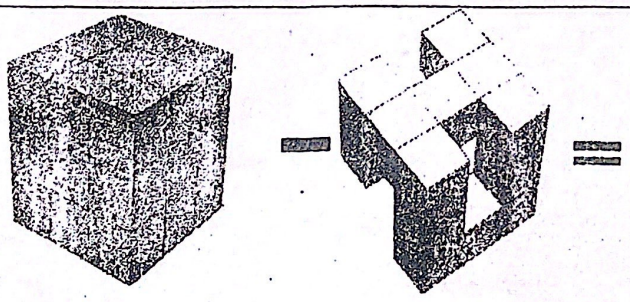

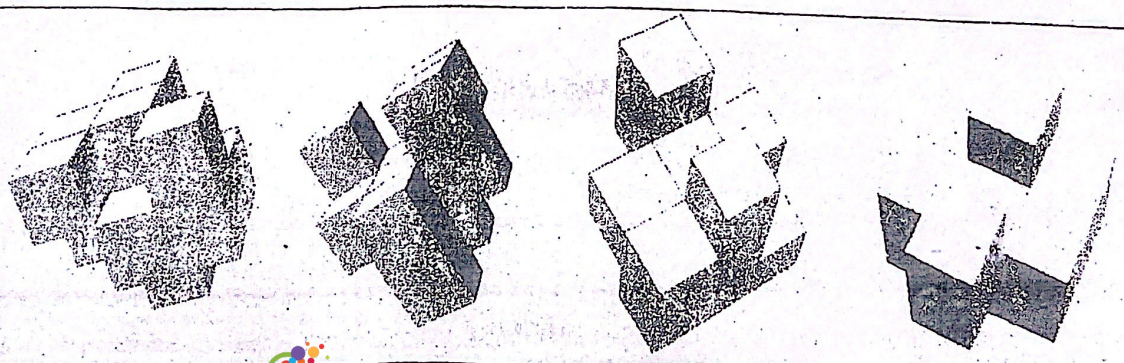

APTITUDE TEST GUIDER
The leading aptitude test guiding programme (University of Moratuwa aptitude tests)

3.3 Imagine you see the view on the picture of the left hand side. Circle the correct arrow on the map that indicates where and which direction you think you are facing.

17

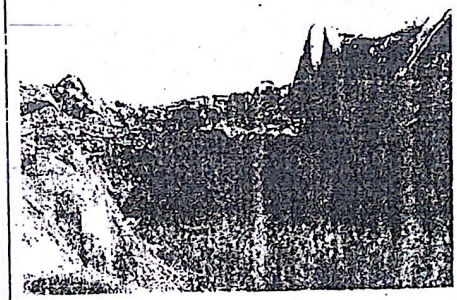

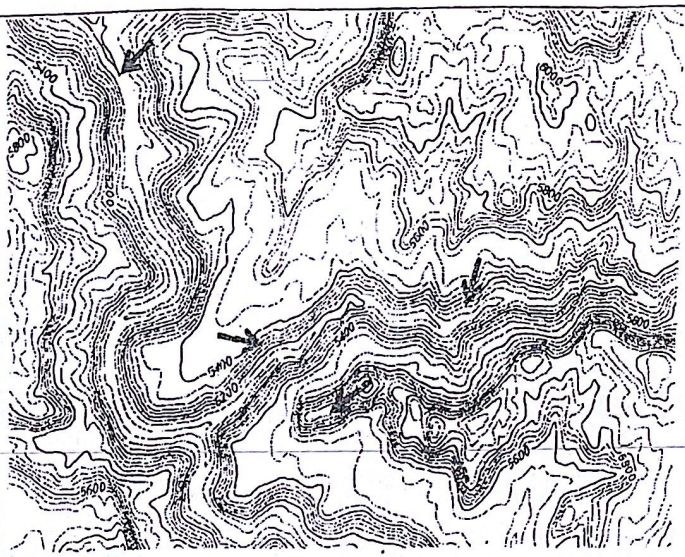

18

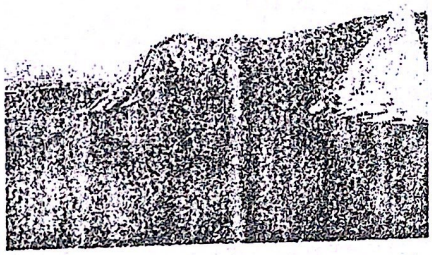

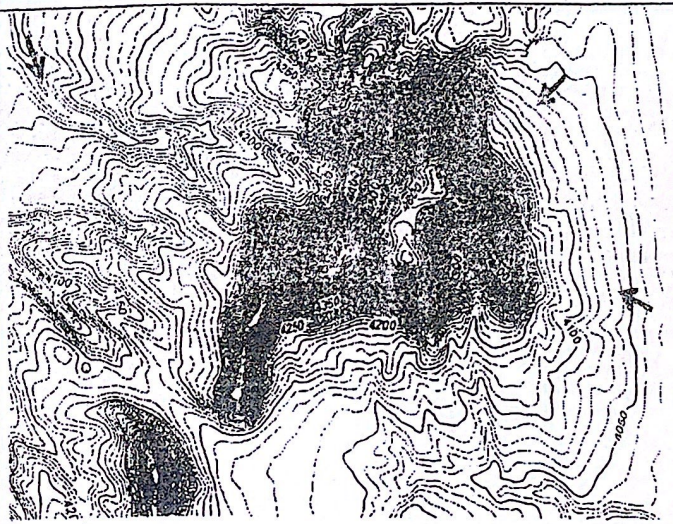

19

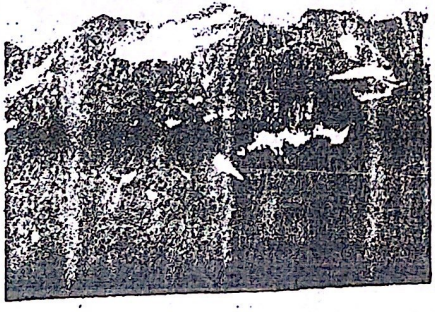

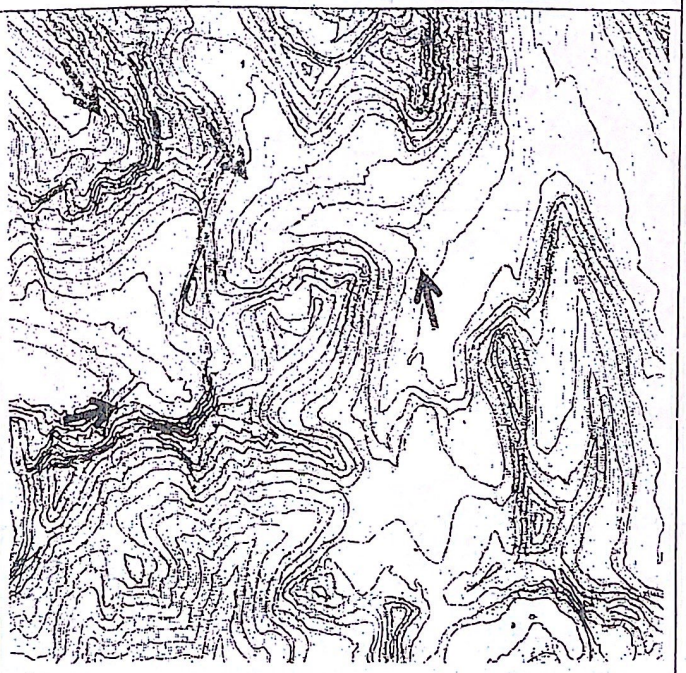

APTITUDE TEST GUIDER
The leading aptitude test guiding programme (University of Moratuwa aptitude tests)